Name : _____ Score : _____

Count & Add

Sums up to 5: S1

1)

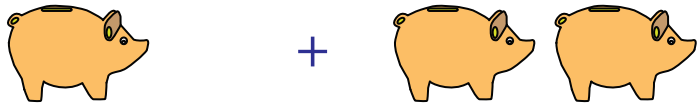

+ = ☐

2)

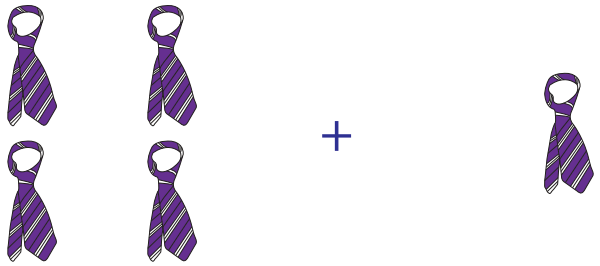

+ = ☐

3)

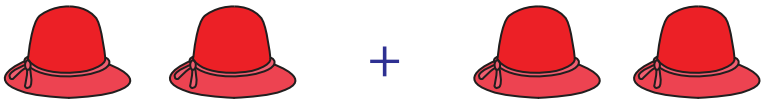

+ = ☐

4)

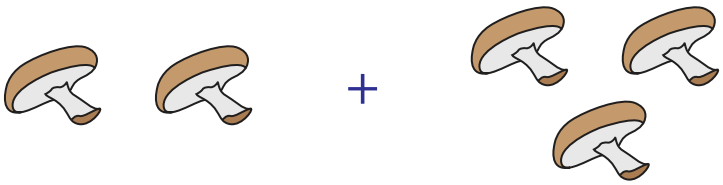

+ = ☐

5)

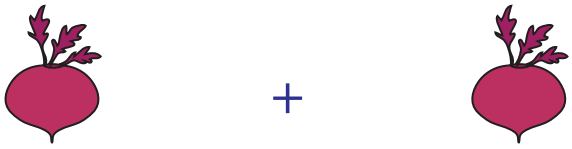

+ = ☐

Name : _____ Score : _____

Answer Key

Count & Add

Sums up to 5: S1

1) 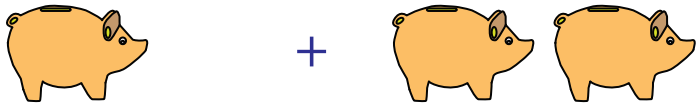 = **3**

2) 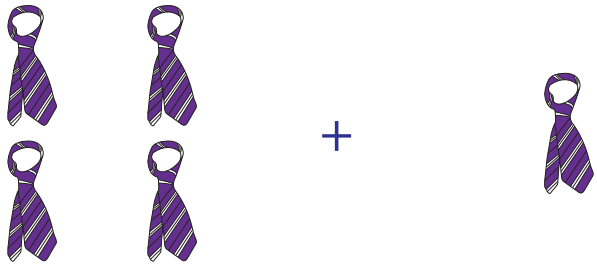 = **5**

3) 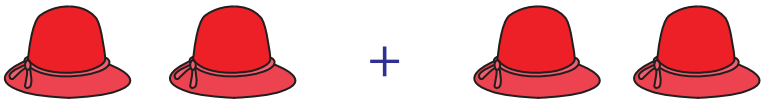 = **4**

4) 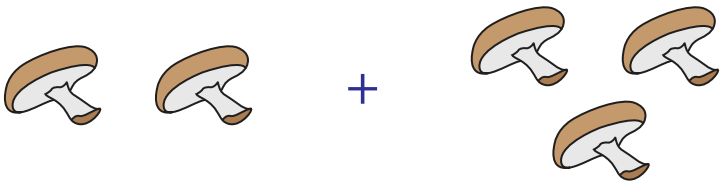 = **5**

5) 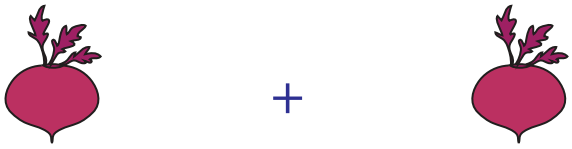 = **2**