Monday

Maths

1

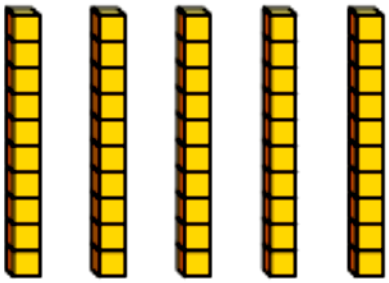

Complete the calculation shown in base 10

5 × 1 ten = ☐ tens

5 × 10 = ☐

2 Work out the multiplications.

a) 2 × 10

b) 4 × 10

c) 10 × 8

d) 7 × 10

e) 10 × 6

f) 3 × 10

3 Match the bar models to the multiplications.

10	10	10	10	10

6	6	6	6	6	6	6	6	6	6

10	10	10	10	10	10	10	10	10	

5 × 10

10 × 9

6 × 10

4

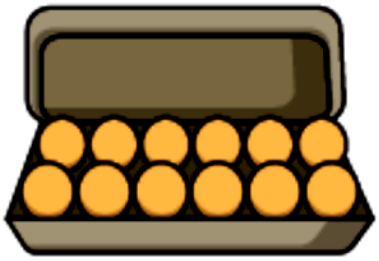

Tom has 10 boxes of eggs.

There are 12 eggs in each box.

How many eggs does he have altogether?

5 Complete the sentences.

Each row has ☐ ten

and ☐ ones.

There are ☐ rows.

The calculation is

☐ × ☐ = ☐

H	T	O
	10	1 1 1
	10	1 1 1
	10	1 1 1
	10	1 1 1
	10	1 1 1
	10	1 1 1
	10	1 1 1
	10	1 1 1
	10	1 1 1
	10	1 1 1

6 Use counters on a place value chart to work out 23 × 10

7 Which of these is the odd one out?

There are 10 teams with 7 players on each team.	There are 10 red flowers and 7 yellow flowers.	There are 7 ten frames with 10 counters in each.

Talk about it with a partner.

English

Slogan/Title	
Rhetorical Question	
Information to persuade the reader to visit the attraction	
Special offers	What else can you do in London?
Picture of attraction	

Topic

Look at the map of London, you can see lots of different landmarks. However, there are six landmarks missing. Can you use the pictures and put each landmark in the correct place along the River Thames?

The Tate Britain 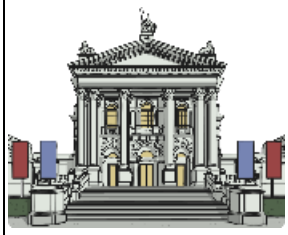	**Big Ben** 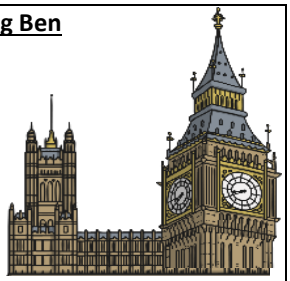
The London Eye 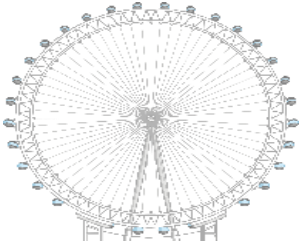	**The Globe** 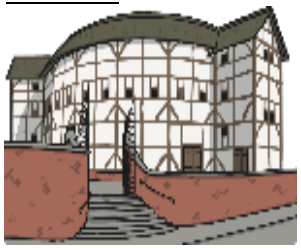
Tower Bridge 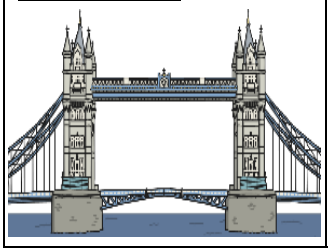	**The Shard** 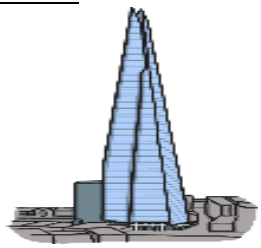

Extension

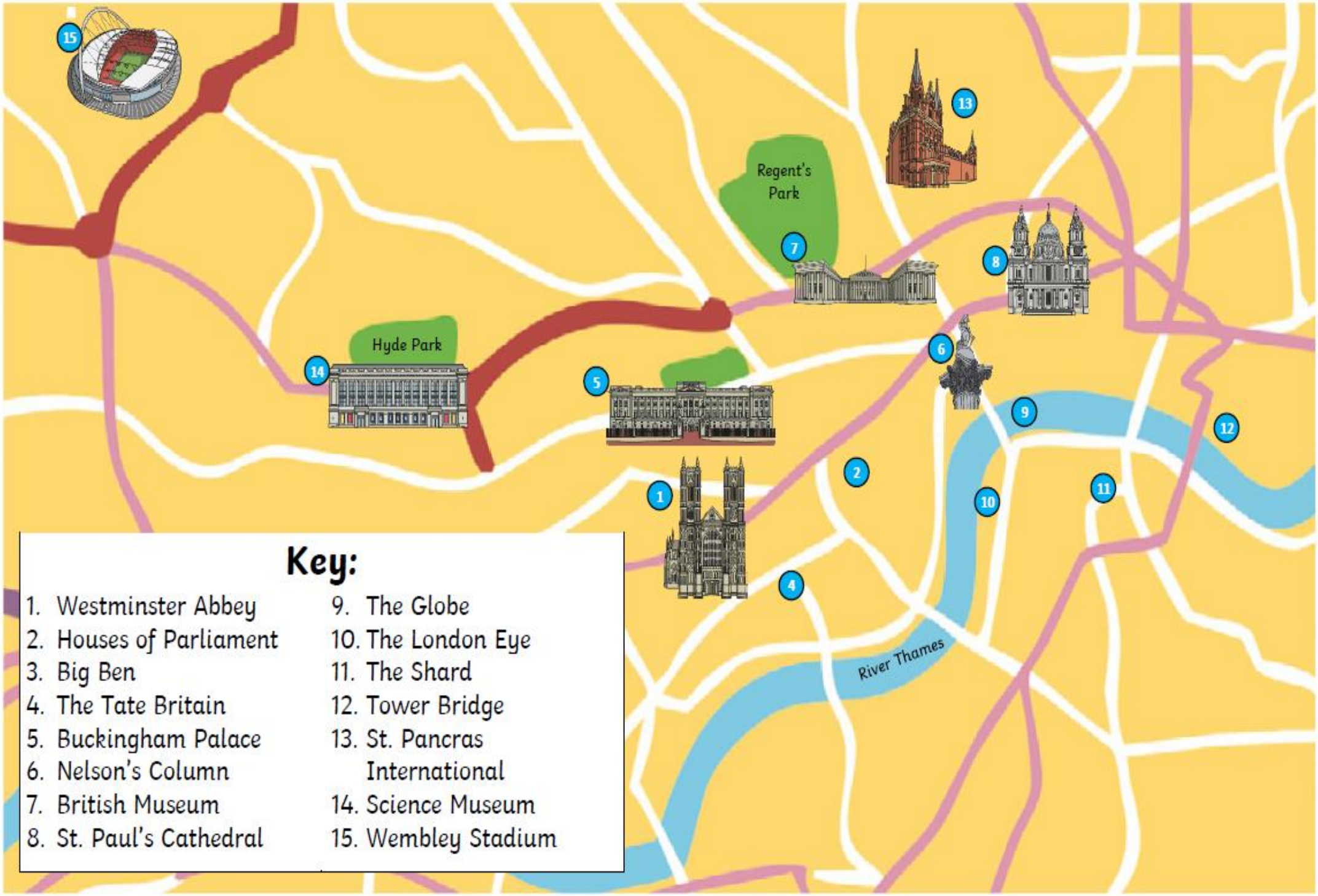

Can you investigate the landmarks and find out some interesting facts and information? Use writing and drawings or pictures to show what you have found out.

Key:

1. Westminster Abbey
2. Houses of Parliament
3. Big Ben
4. The Tate Britain
5. Buckingham Palace
6. Nelson's Column
7. British Museum
8. St. Paul's Cathedral
9. The Globe
10. The London Eye
11. The Shard
12. Tower Bridge
13. St. Pancras International
14. Science Museum
15. Wembley Stadium

Tuesday

Maths

1

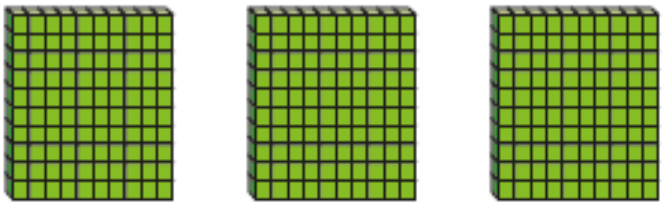

Complete the calculation shown in base 10

3 × 1 hundred = ☐ hundreds 3 × 100 = ☐

2

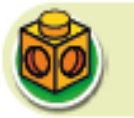

Work out the calculations.

a) 2 × 100 c) 100 × 8 e) 100 × 10

b) 4 × 100 d) 5 × 100 f) 20 × 100

3

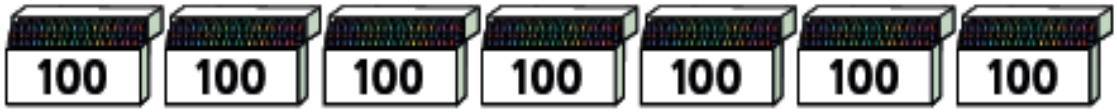

There are 7 boxes of 100 crayons.

Which calculations work out the total number of crayons?

100 + 7 100 × 7 7 + 100 7 × 100

4

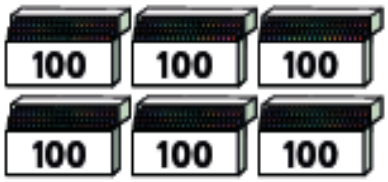

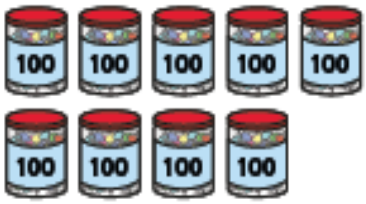

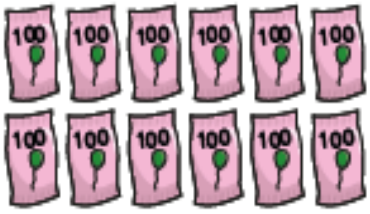

Match the images to the calculations. Work out the calculations.

9 × 100 = ☐ 6 × 100 = ☐ 12 × 100 = ☐

5 Complete the calculations.

a) 32 × 100 = ☐

b) 29 × 100 = ☐

c) 100 × 72 = ☐

d) 5 × 7 × 100 = ☐

e) ☐ × 100 = 6,500

f) 100 × ☐ = 3,000

6

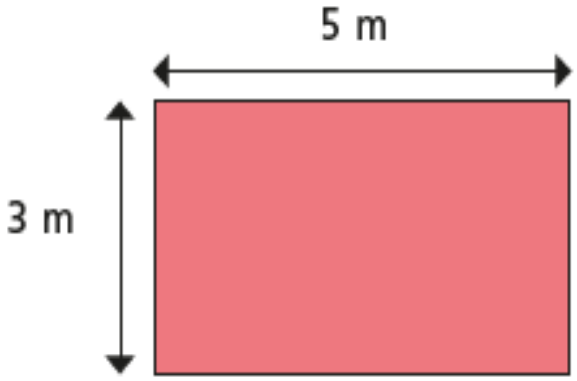

Calculate the perimeter of the rectangle.

Give your answer in centimetres.

7 Write <, > or = to compare the statements.

a) 45 × 100 ◯ 45 × 10

b) 36 × 100 ◯ 100 × 36

c) 100 × 27 ◯ 26 × 100

d) 31 × 100 ◯ 31 × 10 × 10

e) 30 × 10 ◯ 3 × 100

English

Science

What's the sound Mrs Flynn?

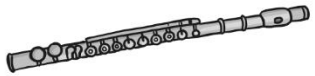
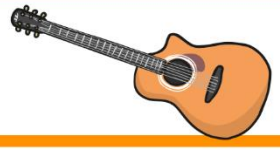
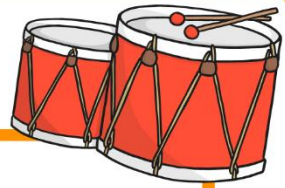

- Use these different objects to explore what sound they make.
- Think of different words to describe what you can hear, see and feel.
- What other objects can you find at home to explore what different sounds they make?
- Take care when using different objects as instruments and ask an adult to help you if you need support.

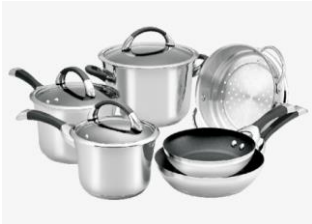
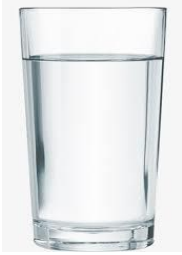
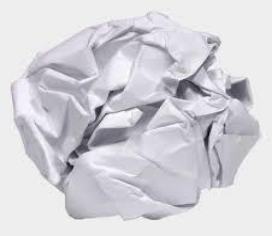
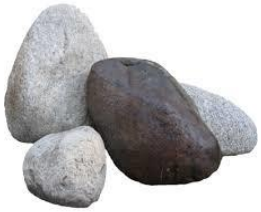

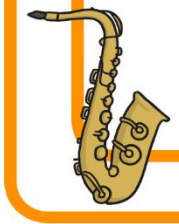
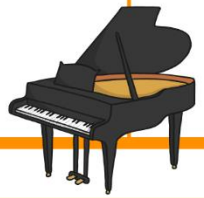
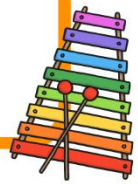

twinkl www.twinkl.co.uk

Wednesday

Maths

1

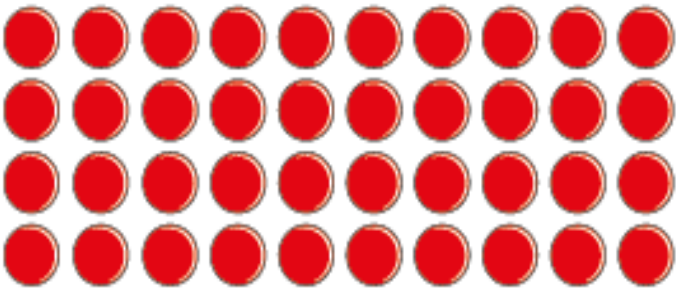

Complete the calculation shown by the array.

40 ÷ 10 = ☐

2 Work out the calculations.

a) 30 ÷ 10

b) 60 ÷ 10

c) 90 ÷ 10

d) 80 ÷ 10

e) 100 ÷ 10

f) 120 ÷ 10

3

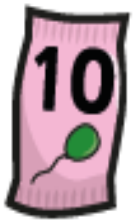

Balloons come in bags of 10

Huan has 130 balloons.

How many bags does he have?

4

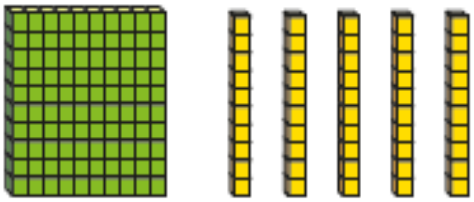

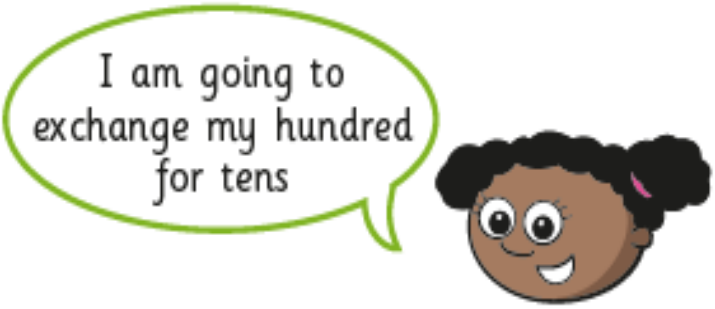

a) Whitney makes 150 using base 10

Complete the sentences.

150 = 1 hundred + ☐ tens

1 hundred = ☐ tens

Whitney has ☐ tens altogether.

150 ÷ 10 = ☐

b) Make 230 using base 10

Complete the sentences.

230 = ☐ hundreds + ☐ tens

☐ hundreds = ☐ tens

There are ☐ tens altogether.

230 ÷ 10 = ☐

5 Mr Smith has this amount of money.

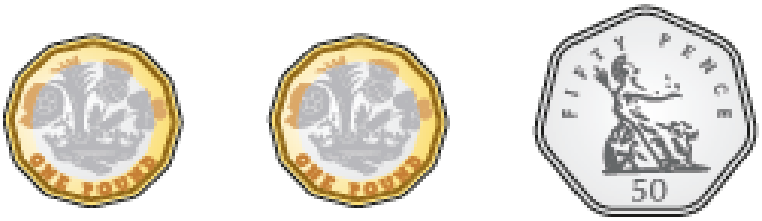

He buys some rulers costing 10p each.

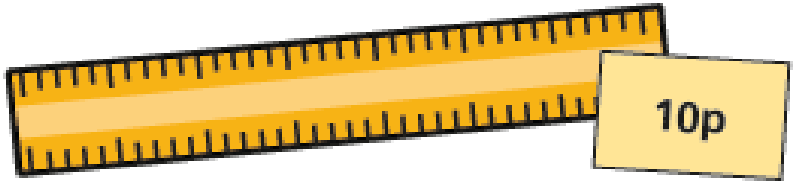

Mr Smith spends all of his money.

How many rulers does he buy?

English

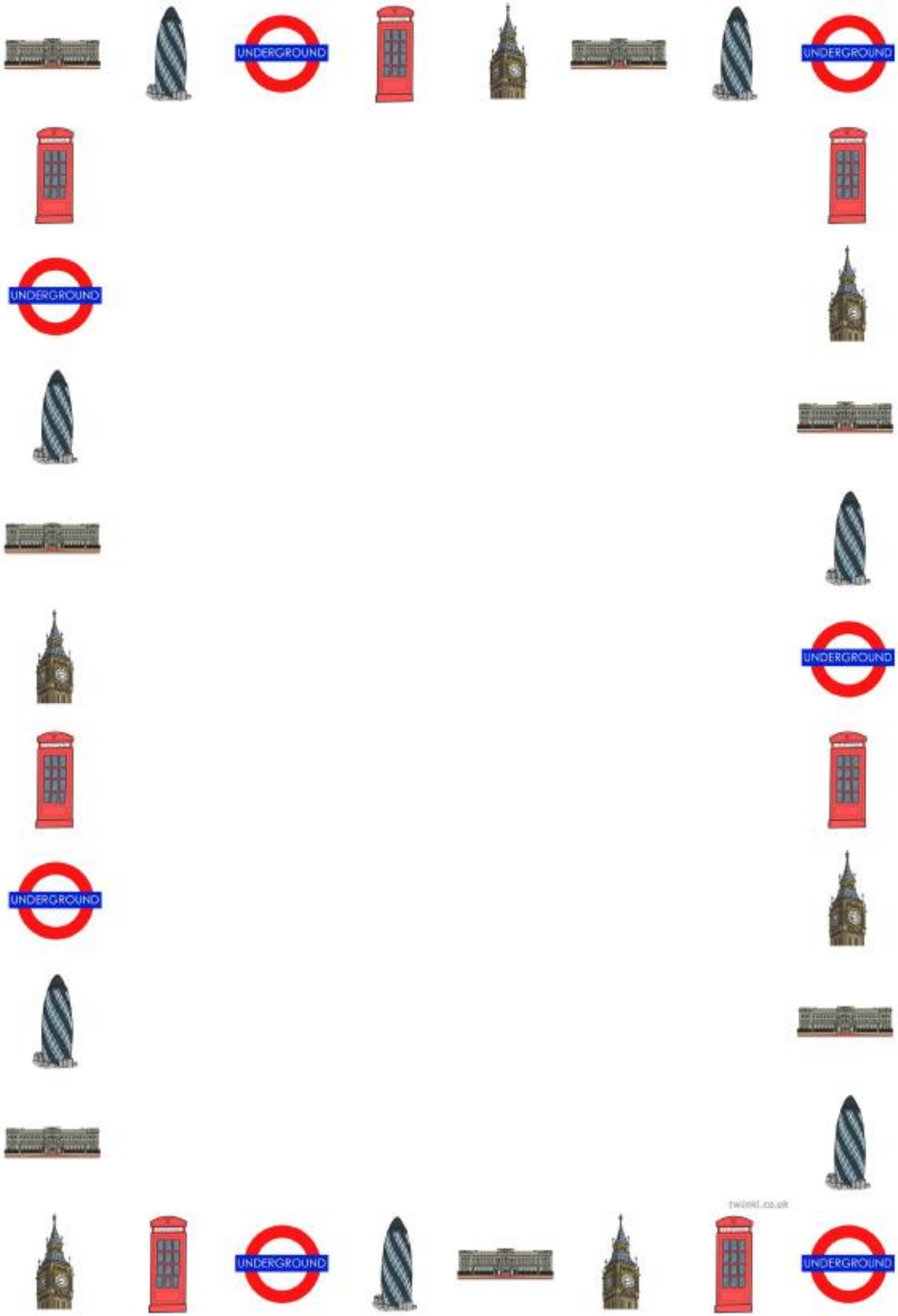
UNDERGROUND
UNDERGROUND
UNDERGROUND
UNDERGROUND
UNDERGROUND
UNDERGROUND
UNDERGROUND
twinkl.co.uk

French

Can you write the names of each colour in French and then choose three different colours, draw the paint bot and write the colour names in French?

Salut!

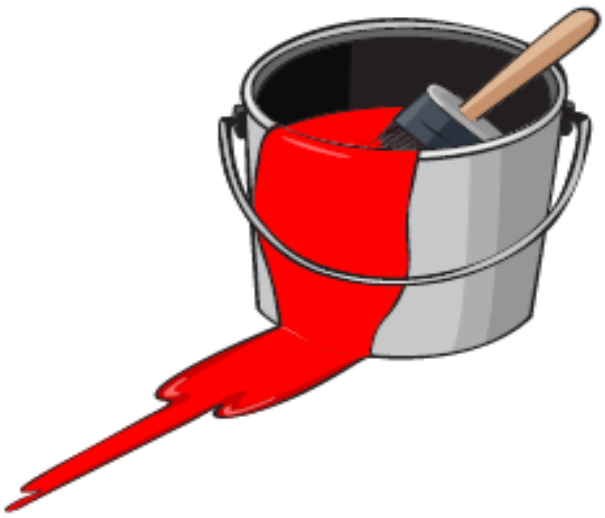

Salut!

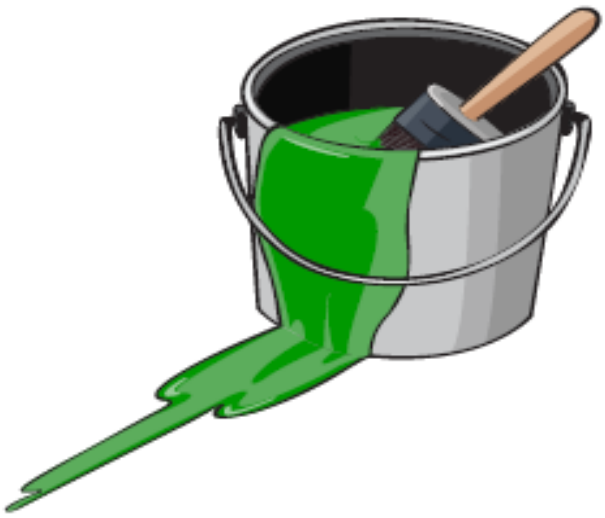

Salut!

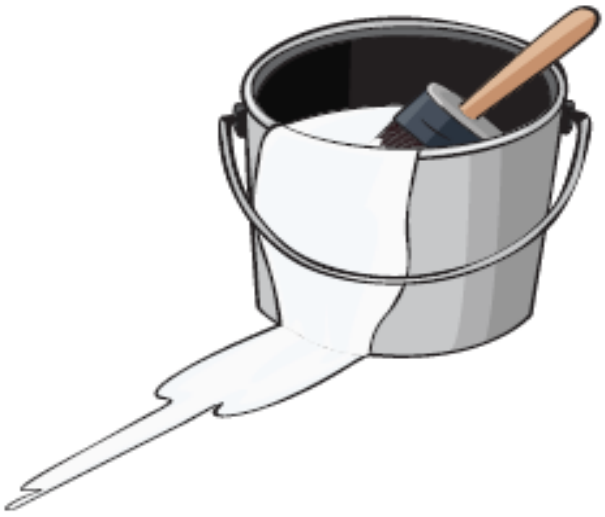

Salut!

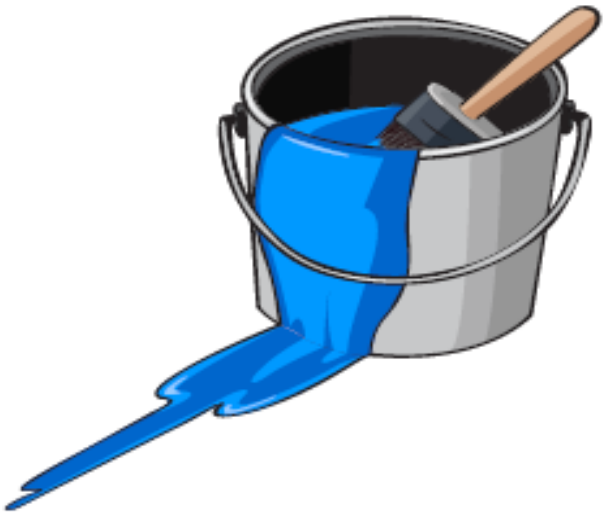

Salut!

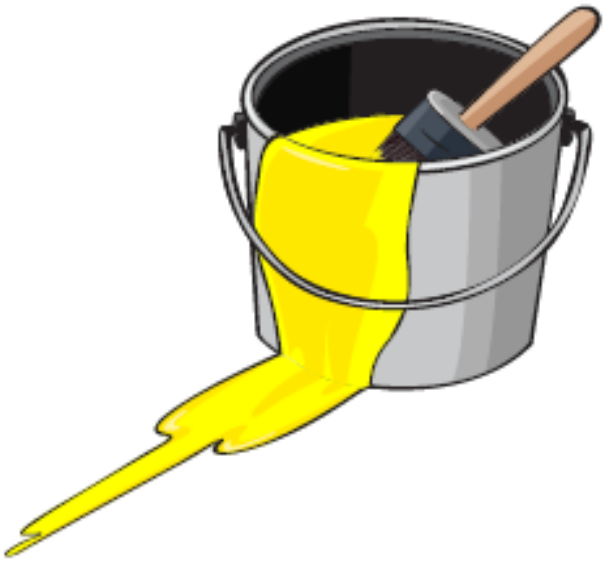

Salut!

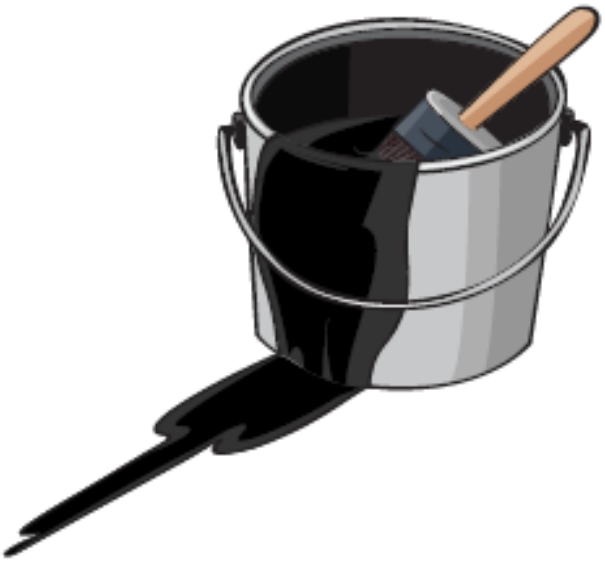

Salut!

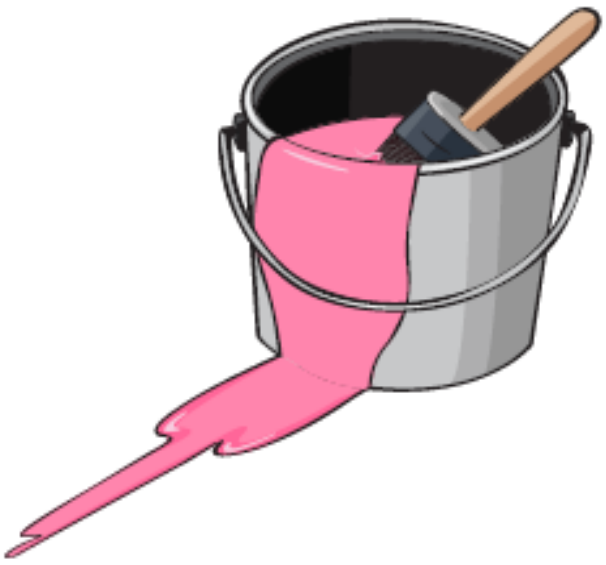

Salut!

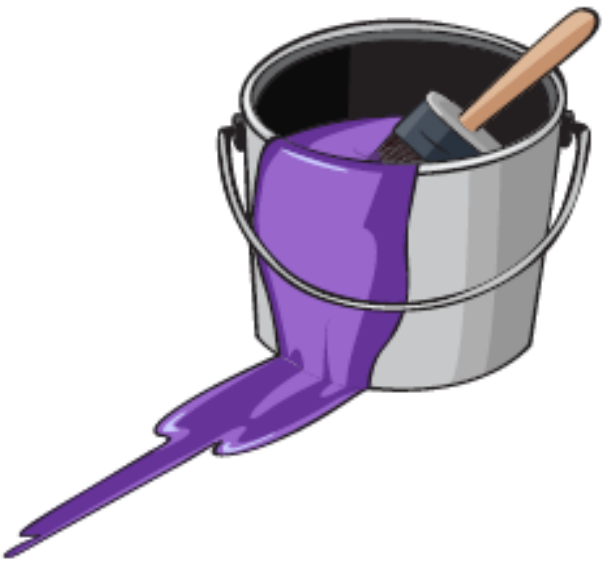

Salut!

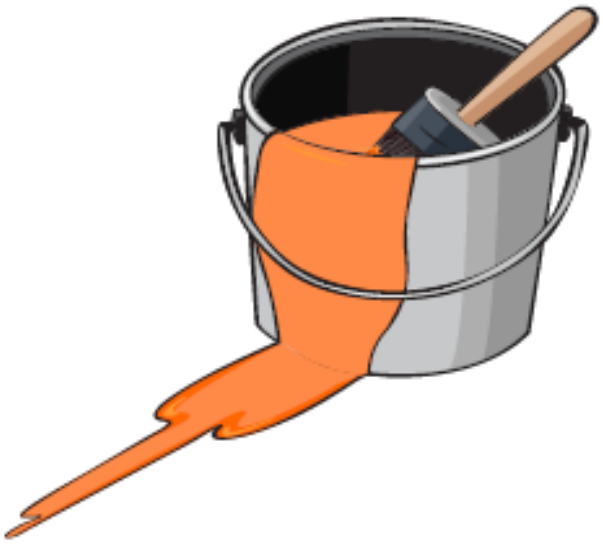

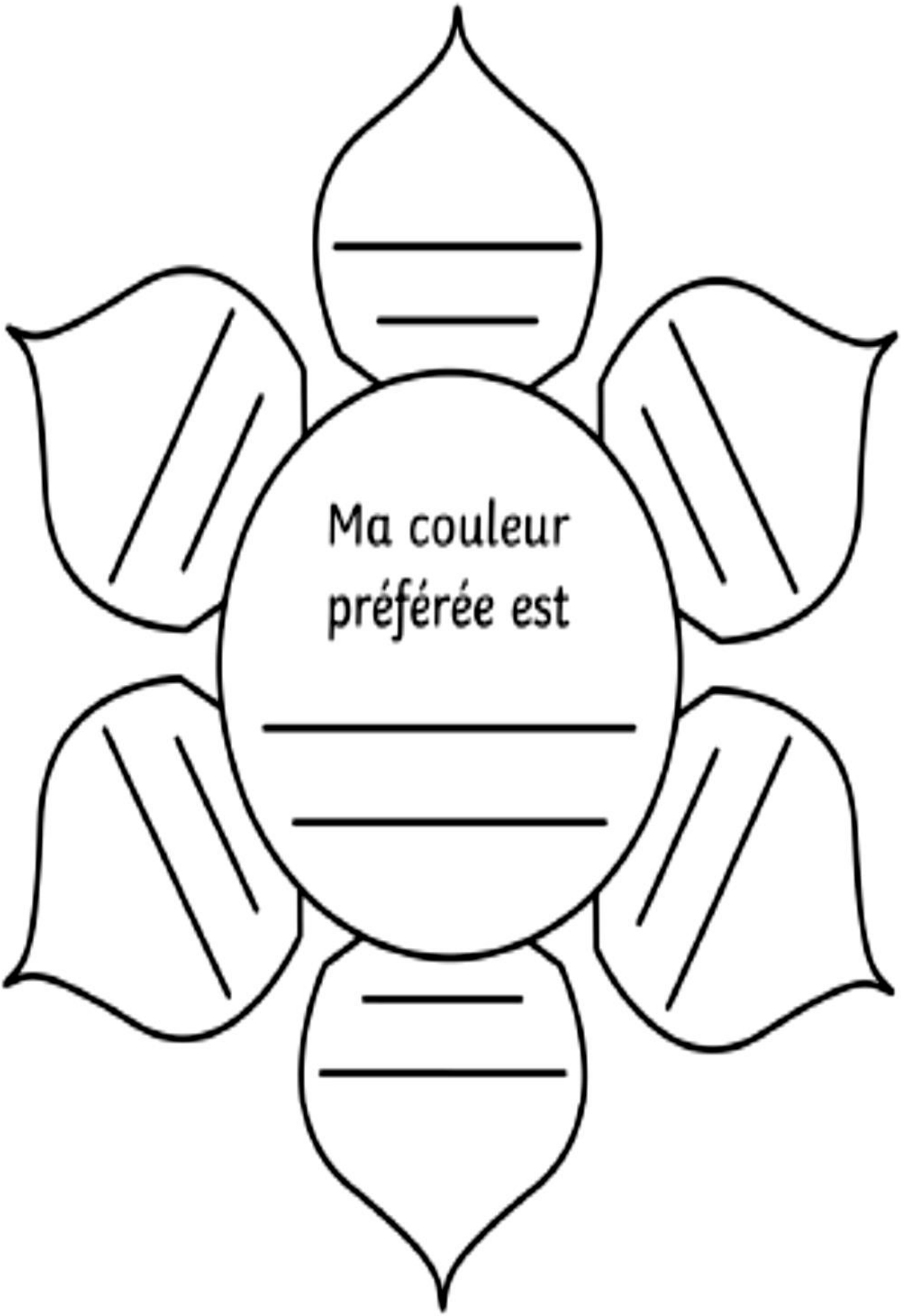
Ma couleur
préférée est

Word List: Les couleurs

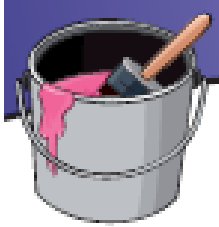

English	French	Copy the French words...
red	rouge	.....
green	vert	.....
white	blanc	.....
blue	bleu	.....
yellow	jaune	.....
black	noir	.....
pink	rose	.....
purple	violet	.....
orange	orange	.....

What colour is it? C'est de quelle couleur?

.....

It's... C'est...

.....

It's pink. C'est rose.

.....